Name: _____

Decimal Multiplication Practice

Use 2 colors to model the multiplication problems

0.

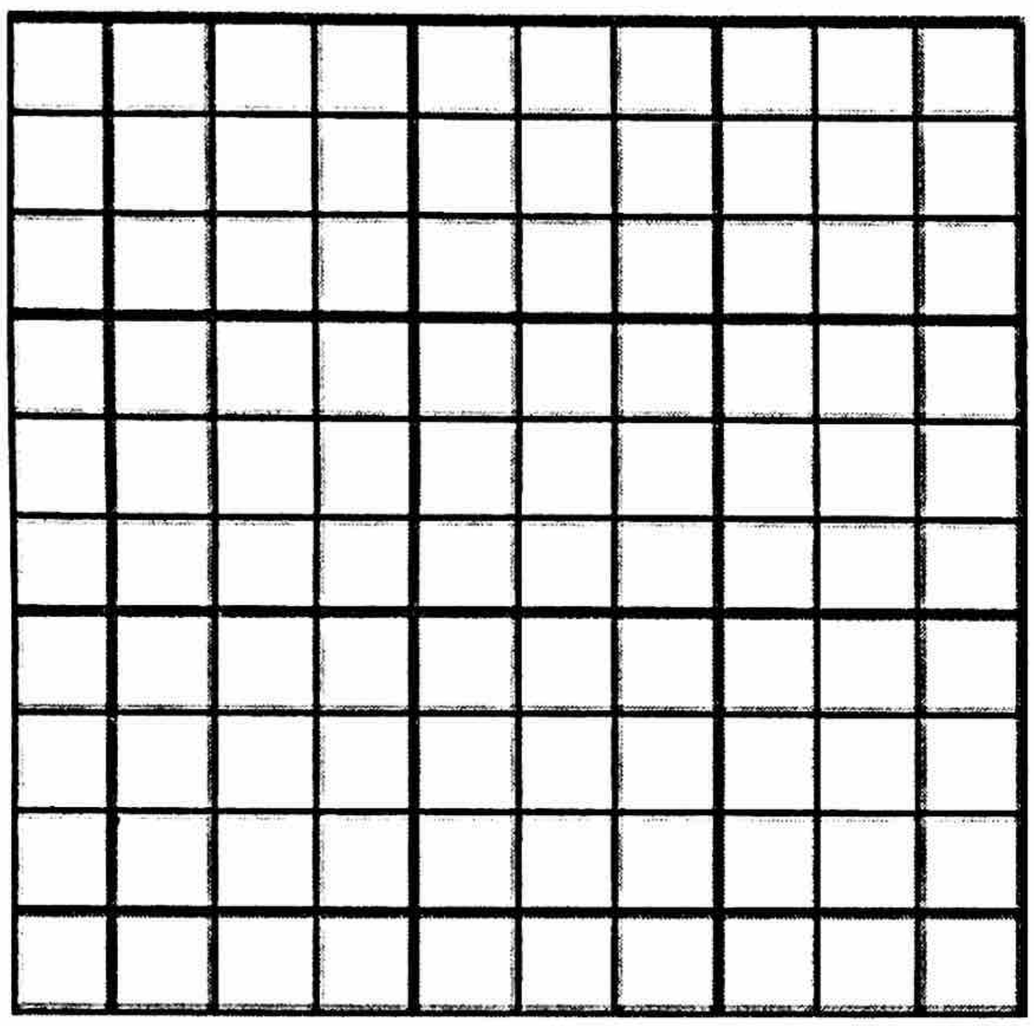

2 x 0.6 = _____

0.

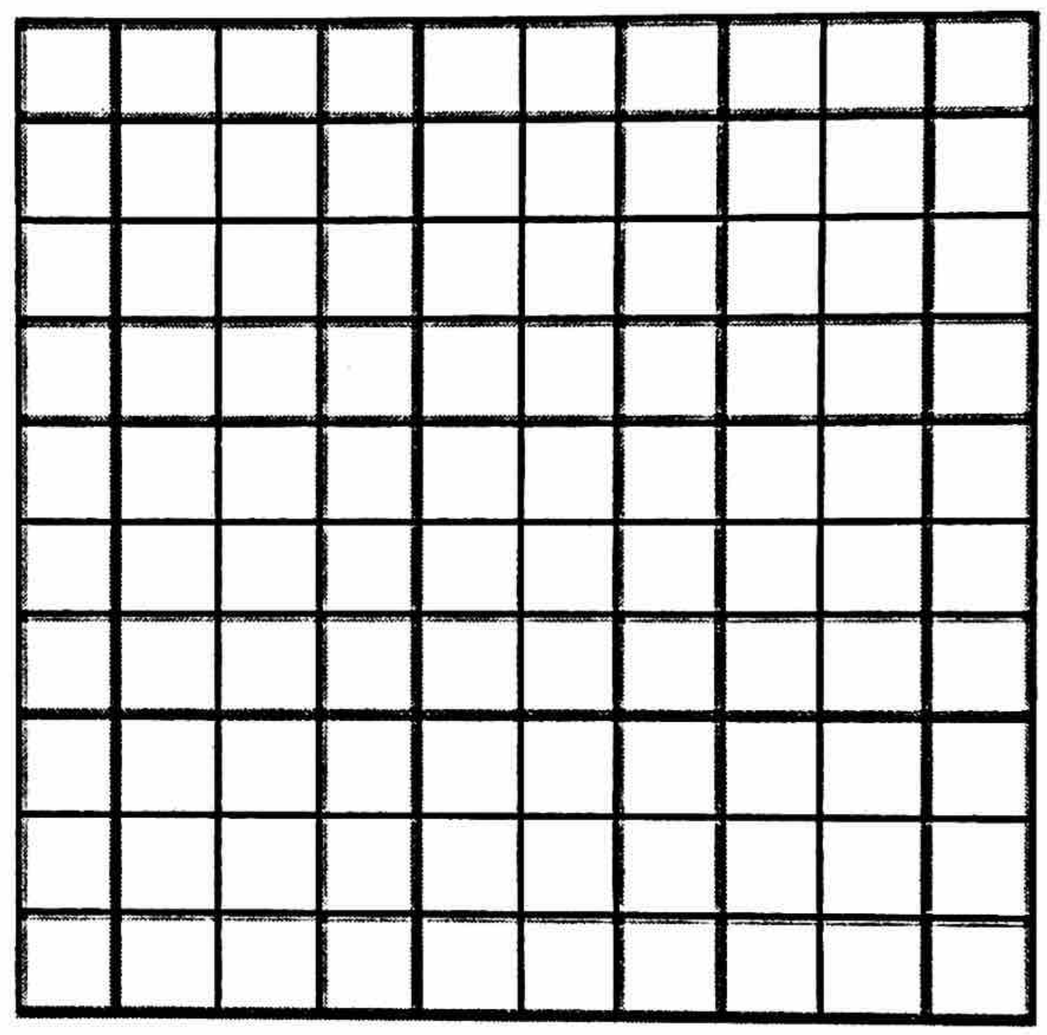

8 x 0.9 = _____

0.

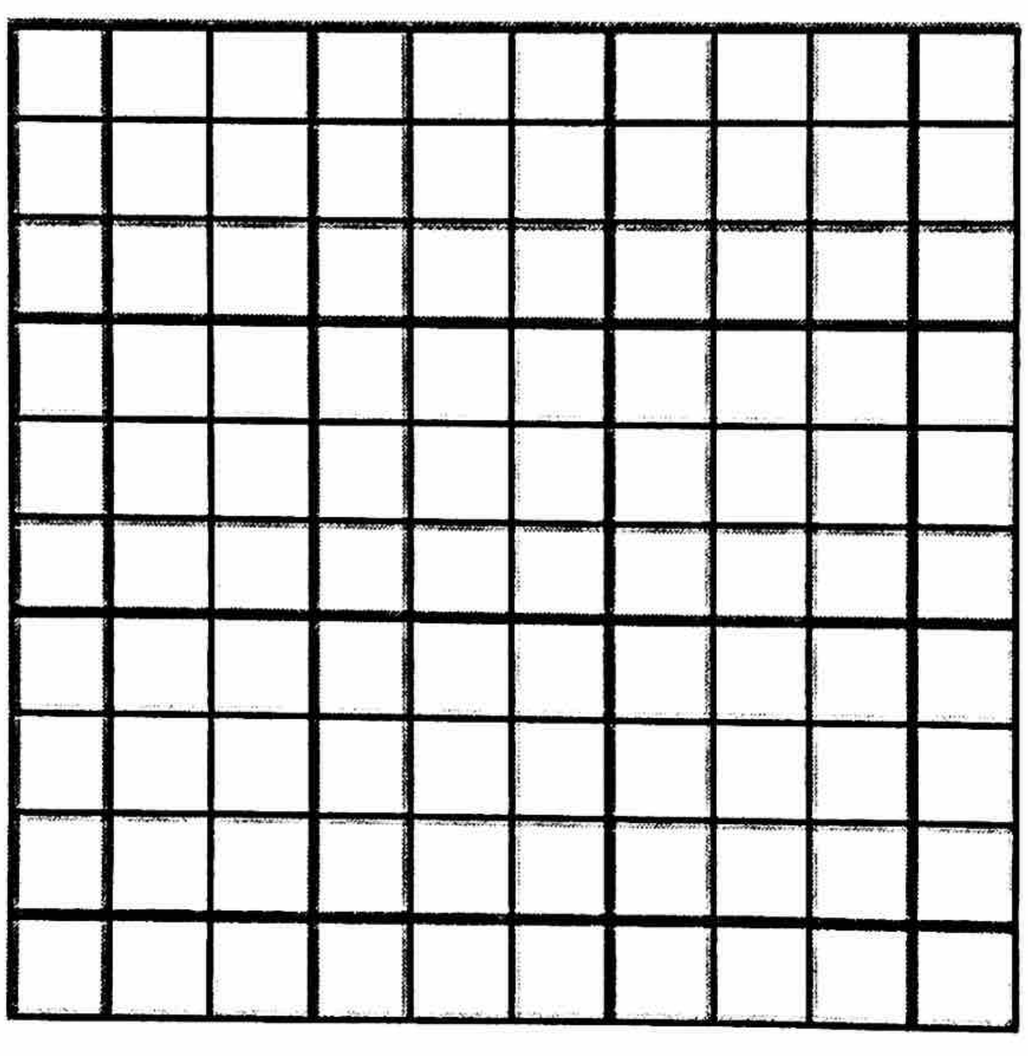

4 x 0.9 = _____

0.

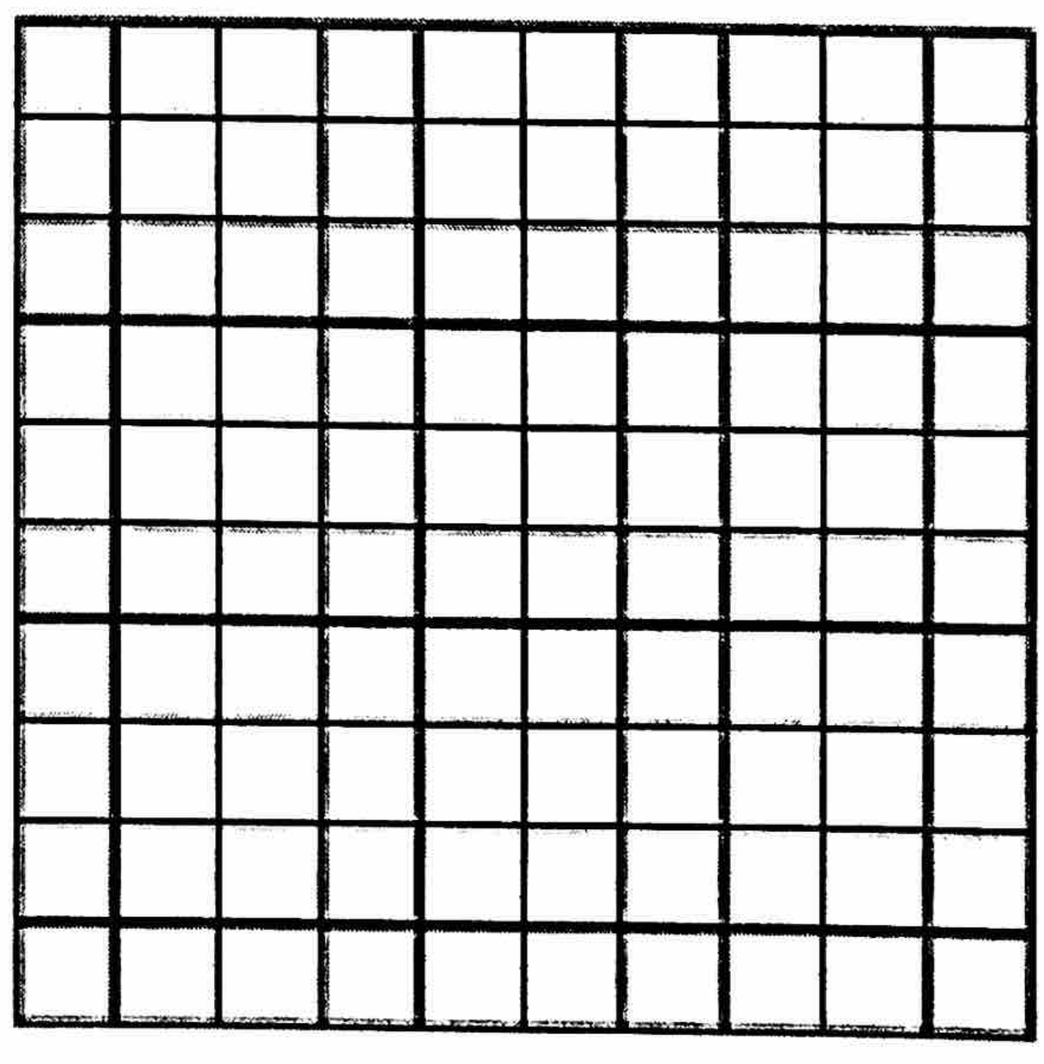

8 x 0.6 = _____

What equation does the model represent?

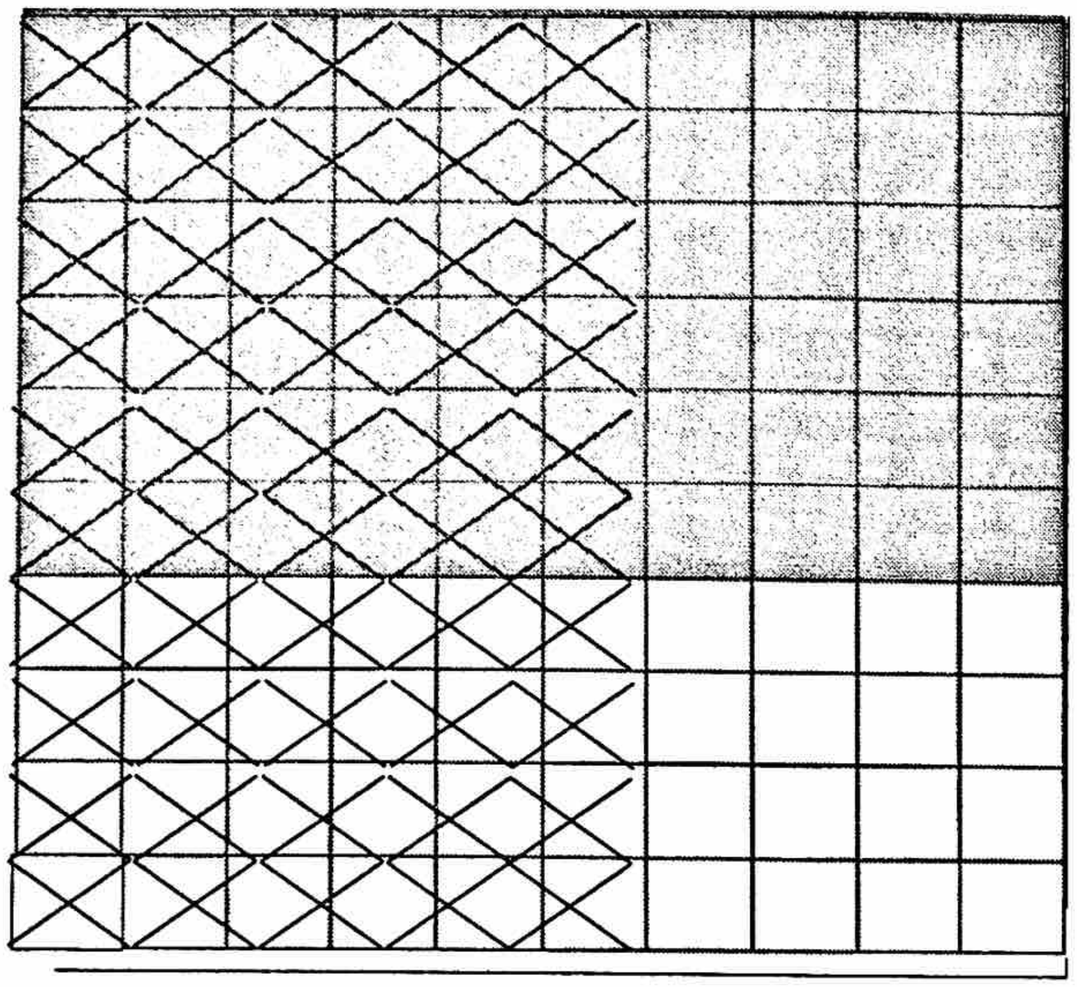

_____ x _____ = _____

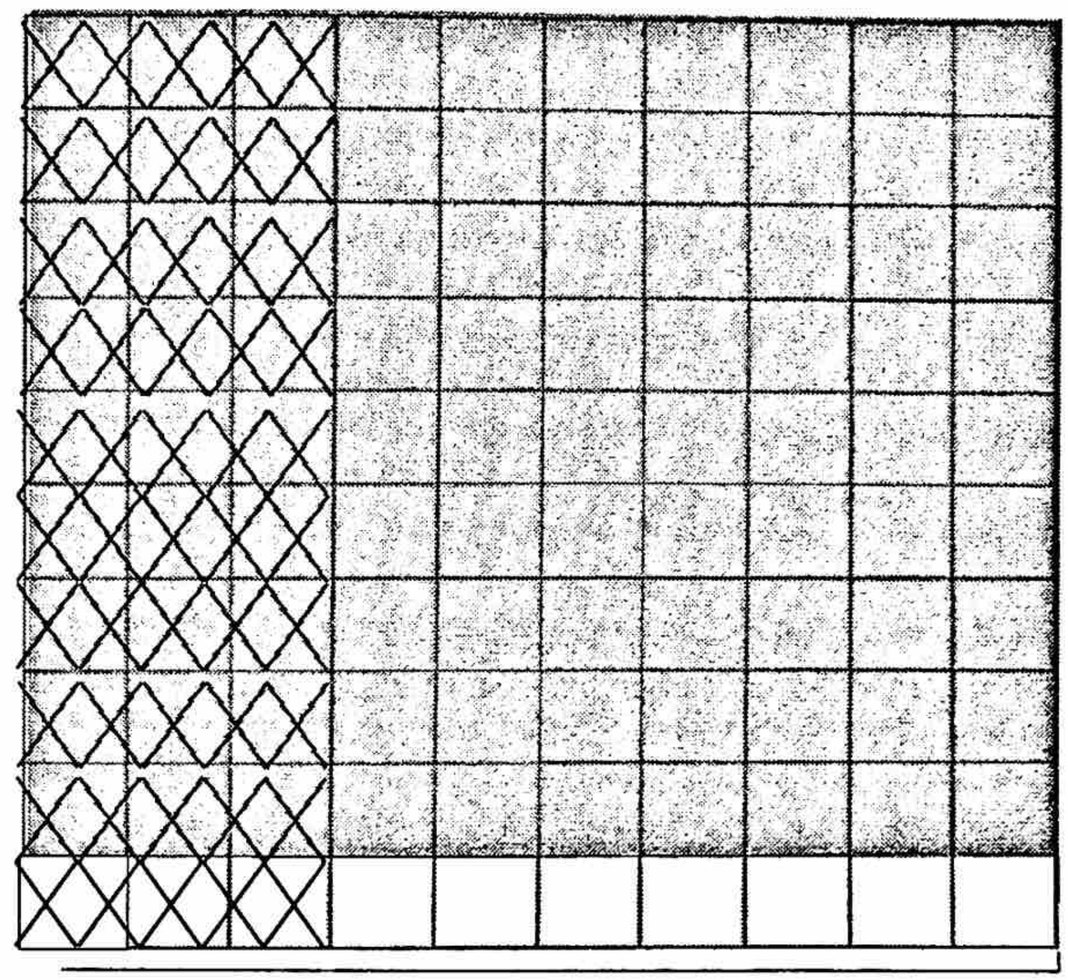

_____ x _____ = _____

Place the decimal point in the correct place:

34.5 x 65.3 = 2 2 5 2 8 5

243.5 x 0.001 = 2 4 3 5

2.23 x 23.1 = 5 1 5 1 3

92.21 x 0. 45 = 4 1 4 9 4 5

Estimate to check your answer:

Round to the nearest whole number:	Round to the nearest whole number:
5.22 x 6.8	9.23 x 5.3
Estimate:	Estimate:
_____ x _____ = _____	_____ x _____ = _____
Multiply:	Multiply: